Safari Park Fractions

Use the fraction bars to help you to solve the safari park problems. Write the numbers in each section of the bars and then give the answer.

1.

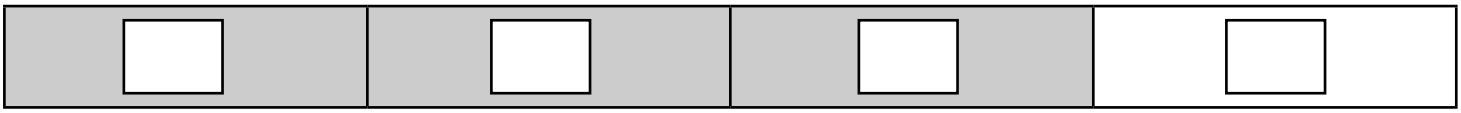

The safari park has 36 monkeys. $\frac{3}{4}$ of the monkeys are squirrel monkeys. How many squirrel monkeys live at the safari park?

2.

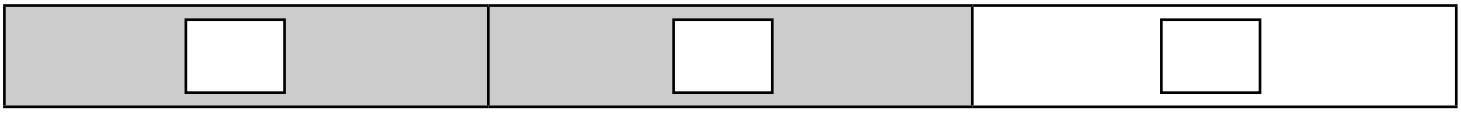

There are different species of cat at the safari park including Asiatic lions, Sumatran tigers and sandcats. $\frac{2}{3}$ of the safari park's 18 cats are big cats. How many big cats live at the safari park?

3.

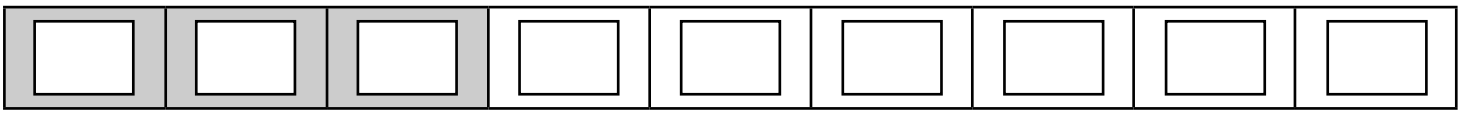

27 of the lemurs at the safari park are ring-tailed lemurs. $\frac{3}{9}$ of those make up one family. How many of the ring-tailed lemurs are related?

4.

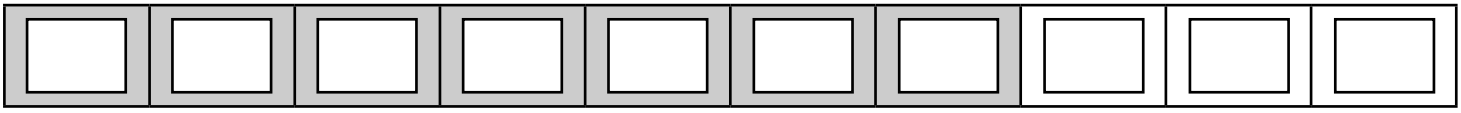

A group of 60 children went on a school trip to the safari park. $\frac{7}{10}$ of the children had never been there before. For how many children was this their first visit?

5.

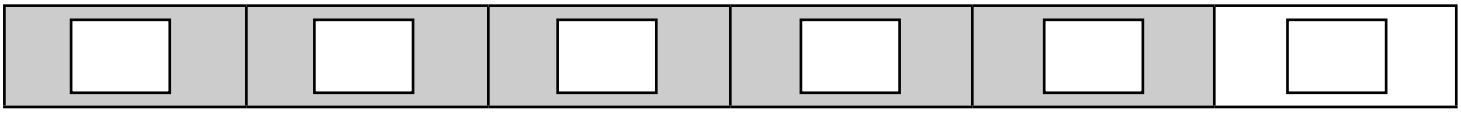

Giraffes, tapirs and antelope are just some of the 54 hoofed animals that live at the safari park. Africa is the native home of $\frac{5}{6}$ of them. How many hoofed animals come from Africa?

6.

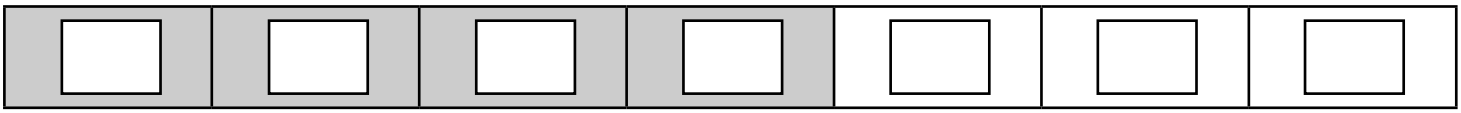

$\frac{4}{7}$ of the safari park's 49 meerkats are female. How many female meerkats live at the safari park?

7.

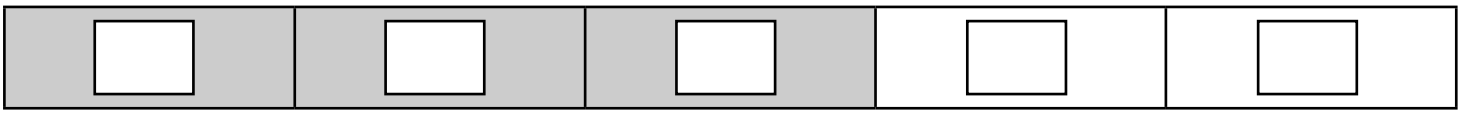

There's a Penguin Talk and Feed show at 3:30. During the feed, the penguins eat $\frac{3}{5}$ of the 60 fish they each eat per day. How many fish does each penguin eat during the Talk and Feed show?

8.

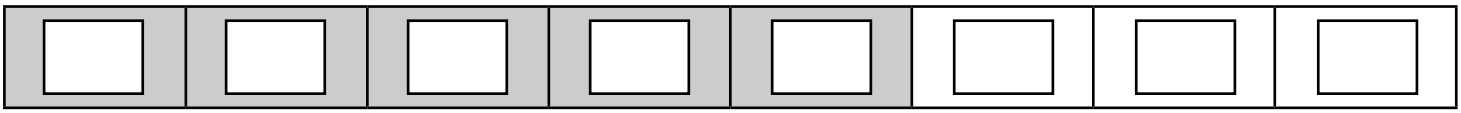

Between 2:00 and 2:30, 88 visitors finished their visit and left the safari park. $\frac{5}{8}$ of those visitors went to the gift shop. How many customers did the gift shop have between 2:00 and 2:30?

9.

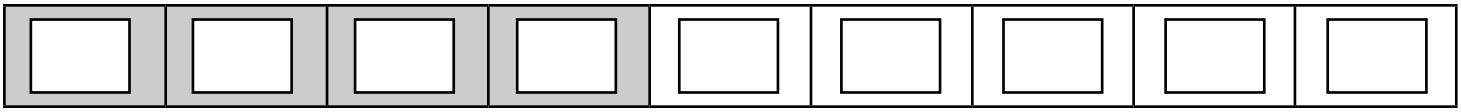

There are 2 species of flamingos living in the safari park, Caribbean and Chilean. Of the 72 flamingos, $\frac{4}{9}$ of them are Caribbean, which are the brightest pink of all flamingos. How many Caribbean flamingos does the safari park have?

10.

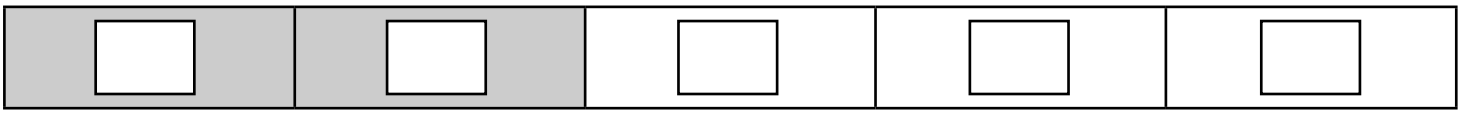

There are 75 species of fish at the safari park, living in marine and freshwater environments. If $\frac{2}{5}$ of the species live in freshwater conditions, how many species are freshwater fish?

Safari Park Fractions

Draw fraction bars to help you to solve the safari park problems.
Can you write the calculations you have used?

1. The safari park has 36 monkeys. $\frac{3}{4}$ of the monkeys are squirrel monkeys. How many squirrel monkeys live at the safari park?

2. There are different species of cat at the safari park including Asiatic lions, Sumatran tigers and sandcats. $\frac{2}{3}$ of the safari park's 18 cats are big cats. How many big cats live at the safari park?

3. 27 of the lemurs at the safari park are ring-tailed lemurs. $\frac{3}{9}$ of those make up one family. How many of the ring-tailed lemurs are related?

4. A group of 60 children went on a school trip to the safari park. $\frac{7}{10}$ of the children had never been there before. For how many children was this their first visit?

5. Giraffes, tapirs and antelope are just some of the 54 hoofed animals that live at the safari park. Africa is the native home of $\frac{5}{6}$ of them. How many hoofed animals come from Africa?

6. $\frac{4}{7}$ of the safari park's 49 meerkats are female. How many female meerkats live at the safari park?

7. There's a Penguin Talk and Feed show at 3:30. During the feed, the penguins eat $\frac{3}{5}$ of the 60 fish they each eat per day. How many fish does each penguin eat during the Talk and Feed show?

8. Between 2:00 and 2:30, 88 visitors finished their visit and left the safari park. $\frac{5}{8}$ of those visitors went to the gift shop. How many customers did the gift shop have between 2:00 and 2:30?

9. There are 2 species of flamingos living in the safari park, Caribbean and Chilean. Of the 72 flamingos, $\frac{4}{9}$ of them are Caribbean, which are the brightest pink of all flamingos. How many Caribbean flamingos does the safari park have?

10. There are 75 species of fish at the safari park, living in marine and freshwater environments. If $\frac{3}{5}$ of the species live in marine conditions, how many species are freshwater fish?

Safari Park Fractions

Record the calculations you use to solve the safari park problems.

1. The safari park has 36 monkeys. $\frac{3}{4}$ of the monkeys are squirrel monkeys. How many squirrel monkeys live at the safari park?

2. There are different species of cat at the safari park including Asiatic lions, Sumatran tigers and sandcats. $\frac{2}{3}$ of the safari park's 18 cats are big cats. How many big cats live at the safari park?

3. 27 of the lemurs at the safari park are ring-tailed lemurs. $\frac{3}{9}$ of those make up one family. How many of the ring-tailed lemurs are related?

4. A group of 60 children went on a school trip to the safari park. $\frac{7}{10}$ of the children had never been there before. For how many children was this their first visit?

5. Giraffes, tapirs and antelope are just some of the 54 hoofed animals that live at the safari park. Africa is the native home of $\frac{5}{6}$ of them. How many hoofed animals come from Africa?

6. $\frac{4}{7}$ of the safari park's 49 meerkats are female. How many female meerkats live at the safari park?

7. There's a Penguin Talk and Feed show at 3:30. During the feed, the penguins eat $\frac{3}{5}$ of the 60 fish they each eat per day. How many fish does each penguin eat during the Talk and Feed show?

8. Between 2:00 and 2:30, 88 visitors finished their visit and left the safari park. $\frac{5}{8}$ of those visitors went to the gift shop. How many customers did the gift shop have between 2:00 and 2:30?

9. There are 2 species of flamingos living in the safari park, Caribbean and Chilean. Of the 72 flamingos, $\frac{4}{9}$ of them are Caribbean, which are the brightest pink of all flamingos. How many Caribbean flamingos does the safari park have?

10. There are 75 species of fish at the safari park, living in marine and freshwater environments. If $\frac{3}{5}$ of the species live in marine conditions, how many species are freshwater fish?

Can you write your own safari park problems for a friend to solve?

Safari Park Fractions Answers

Use the fraction bars to help you to solve the safari park problems. Write the numbers in each section of the bars and then give the answer.

1. The safari park has 36 monkeys. $\frac{3}{4}$ of the monkeys are squirrel monkeys. How many squirrel monkeys live at the safari park?

9	9	9	9

$\frac{3}{4}$ of 36 9 × 3 = 27 or 9 + 9 + 9 =27 27 squirrel monkeys live at the safari park.

2. There are different species of cat at the safari park including Asiatic lions, Sumatran tigers and sandcats. $\frac{2}{3}$ of the safari park's 18 cats are big cats. How many big cats live at the safari park?

6	6	6

$\frac{2}{3}$ of 18 6 × 2 = 12 or 6 + 6 = 12 12 big cats live at the safari park.

3. 27 of the lemurs at the safari park are ring-tailed lemurs. $\frac{3}{9}$ of those make up one family. How many of the ring-tailed lemurs are related?

3	3	3	3	3	3	3	3	3

$\frac{3}{9}$ of 27 3 × 3 = 9 or 3 + 3 + 3 = 9 9 of the ring-tailed lemurs are related.

4. A group of 60 children went on a school trip to the safari park. $\frac{7}{10}$ of the children had never been there before. For how many children was this their first visit?

6	6	6	6	6	6	6	6	6	6

$\frac{7}{10}$ of 60 6 × 7 = 42 or 6 + 6 + 6 + 6 + 6 + 6 + 6 = 42 42 of the children were on their first visit to the safari park.

5. Giraffes, tapirs and antelope are just some of the 54 hoofed animals that live at the safari park. Africa is the native home of $\frac{5}{6}$ of them. How many hoofed animals come from Africa?

9	9	9	9	9	9

$\frac{5}{6}$ of 54 9 × 5 = 45 or 9 + 9 + 9 + 9 + 9 = 45 45 of the hoofed animals come from Africa.

6. $\frac{4}{7}$ of the safari park's 49 meerkats are female. How many female meerkats live at the safari park?

7	7	7	7	7	7	7

$\frac{4}{7}$ of 49 7 × 4 = 28 or 7 + 7 + 7 + 7 = 28 28 of the meerkats are female.

7. There's a Penguin Talk and Feed show at 3:30. During the feed, the penguins eat $\frac{3}{5}$ of the 60 fish they each eat per day. How many fish does each penguin eat during the Talk and Feed show?

12	12	12	12	12

$\frac{3}{5}$ of 60 12 x 3 = 36 or 12 + 12 + 12 = 36 36 fish are eaten by each penguin during the Talk and Feed show.

8. Between 2:00 and 2:30, 88 visitors finished their visit and left the safari park. $\frac{5}{8}$ of those visitors went to the gift shop. How many customers did the gift shop have between 2:00 and 2:30?

11	11	11	11	11	11	11	11

$\frac{5}{8}$ of 88 11 x 5 = 55 or 11 + 11 + 11 + 11 + 11 = 55 55 customers went to the gift shop between 2:00–2:30.

9. There are 2 species of flamingos living in the safari park, Caribbean and Chilean. Of the 72 flamingos, $\frac{4}{9}$ of them are Caribbean, which are the brightest pink of all flamingos. How many Caribbean flamingos does the safari park have?

8	8	8	8	8	8	8	8	8

$\frac{4}{9}$ of 72 8 × 4 = 32 or 8 + 8 + 8 + 8 = 32 32 Caribbean flamingos live at the safari park.

10. There are 75 species of fish at the safari park, living in marine and freshwater environments. If $\frac{2}{5}$ of the species live in freshwater conditions, how many species are freshwater fish?

15	15	15	15	15

$\frac{2}{5}$ of 75 15 × 2 = 30 or 15 + 15 = 30 30 of the fish species are freshwater fish.

Safari Park Fractions Answers

Draw fraction bars to help you to solve the safari park problems.
Can you write the calculations you have used?

1. The safari park has 36 monkeys. $\frac{3}{4}$ of the monkeys are squirrel monkeys. How many squirrel monkeys live at the safari park?

9	9	9	9

$\frac{3}{4}$ of 36 9 × 3 = 27 or 9 + 9 + 9 =27 27 squirrel monkeys live at the safari park.

2. There are different species of cat at the safari park including Asiatic lions, Sumatran tigers and sandcats. $\frac{2}{3}$ of the safari park's 18 cats are big cats. How many big cats live at the safari park?

6	6	6

$\frac{2}{3}$ of 18 6 × 2 = 12 or 6 + 6 = 12 12 big cats live at the safari park.

3. 27 of the lemurs at the safari park are ring-tailed lemurs. $\frac{3}{9}$ of those make up one family. How many of the ring-tailed lemurs are related?

3	3	3	3	3	3	3	3	3

$\frac{3}{9}$ of 27 3 × 3 = 9 or 3 + 3 + 3 = 9 9 of the ring-tailed lemurs are related.

4. A group of 60 children went on a school trip to the safari park. $\frac{7}{10}$ of the children had never been there before. For how many children was this their first visit?

6	6	6	6	6	6	6	6	6	6

$\frac{7}{10}$ of 60 6 × 7 = 42 or 6 + 6 + 6 + 6 + 6 + 6 + 6 = 42 42 of the children were on their first visit to the safari park.

5. Giraffes, tapirs and antelope are just some of the 54 hoofed animals that live at the safari park. Africa is the native home of $\frac{5}{6}$ of them. How many hoofed animals come from Africa?

9	9	9	9	9	9

$\frac{5}{6}$ of 54 9 × 5 = 45 or 9 + 9 + 9 + 9 + 9 = 45 45 of the hoofed animals come from Africa.

6. $\frac{4}{7}$ of the safari park's 49 meerkats are female. How many female meerkats live at the safari park?

7	7	7	7	7	7	7

$\frac{4}{7}$ of 49 7 × 4 = 28 or 7 + 7 + 7 + 7 = 28 28 of the meerkats are female.

7. There's a Penguin Talk and Feed show at 3:30. During the feed, the penguins eat $\frac{3}{5}$ of the 60 fish they each eat per day. How many fish does each penguin eat during the Talk and Feed show?

12	12	12	12	12

$\frac{3}{5}$ of 60 12 x 3 = 36 or 12 + 12 + 12 = 36 36 fish are eaten by each penguin during the Talk and Feed show.

8. Between 2:00 and 2:30, 88 visitors finished their visit and left the safari park. $\frac{5}{8}$ of those visitors went to the gift shop. How many customers did the gift shop have between 2:00 and 2:30?

11	11	11	11	11	11	11	11

$\frac{5}{8}$ of 88 11 x 5 = 55 or 11 + 11 + 11 + 11 + 11 = 55 55 customers went to the gift shop between 2:00–2:30.

9. There are 2 species of flamingos living in the safari park, Caribbean and Chilean. Of the 72 flamingos, $\frac{4}{9}$ of them are Caribbean, which are the brightest pink of all flamingos. How many Caribbean flamingos does the safari park have?

8	8	8	8	8	8	8	8	8

$\frac{4}{9}$ of 72 8 × 4 = 32 or 8 + 8 + 8 + 8 = 32 32 Caribbean flamingos live at the safari park.

10. There are 75 species of fish at the safari park, living in marine and freshwater environments. If $\frac{3}{5}$ of the species live in marine conditions, how many species are freshwater fish?

15	15	15	15	15

$1 - \frac{3}{5} = \frac{2}{5}$ so $\frac{2}{5}$ of 75 are freshwater fish. 15 × 2 = 30 or 15 + 15 = 30 30 of the fish species are freshwater fish.

Safari Park Fractions Answers

Draw fraction bars to help you to solve the safari park problems.
Can you write the calculations you have used?

1. The safari park has 36 monkeys. $\frac{3}{4}$ of the monkeys are squirrel monkeys. How many squirrel monkeys live at the safari park?

$\frac{3}{4}$ of 36 9 × 3 = 27 or 9 + 9 + 9 =27 27 squirrel monkeys live at the safari park.

2. There are different species of cat at the safari park including Asiatic lions, Sumatran tigers and sandcats. $\frac{2}{3}$ of the safari park's 18 cats are big cats. How many big cats live at the safari park?

$\frac{2}{3}$ of 18 6 × 2 = 12 or 6 + 6 = 12 12 big cats live at the safari park.

3. 27 of the lemurs at the safari park are ring-tailed lemurs. $\frac{3}{9}$ of those make up one family. How many of the ring-tailed lemurs are related?

$\frac{3}{9}$ of 27 3 × 3 = 9 or 3 + 3 + 3 = 9 9 of the ring-tailed lemurs are related.

4. A group of 60 children went on a school trip to the safari park. $\frac{7}{10}$ of the children had never been there before. For how many children was this their first visit?

$\frac{7}{10}$ of 60 6 × 7 = 42 or 6 + 6 + 6 + 6 + 6 + 6 + 6 = 42 42 of the children were on their first visit to the safari park.

5. Giraffes, tapirs and antelope are just some of the 54 hoofed animals that live at the safari park. Africa is the native home of $\frac{5}{6}$ of them. How many hoofed animals come from Africa?

$\frac{5}{6}$ of 54 9 × 5 = 45 or 9 + 9 + 9 + 9 + 9 = 45 45 of the hoofed animals come from Africa.

6. $\frac{4}{7}$ of the safari park's 49 meerkats are female. How many female meerkats live at the safari park?

$\frac{4}{7}$ of 49 7 × 4 = 28 or 7 + 7 + 7 + 7 = 28 28 of the meerkats are female.

7. There's a Penguin Talk and Feed show at 3:30. During the feed, the penguins eat $\frac{3}{5}$ of the 60 fish they each eat per day. How many fish does each penguin eat during the Talk and Feed show?

$\frac{3}{5}$ of 60 12 x 3 = 36 or 12 + 12 + 12 = 36 36 fish are eaten by each penguin during the Talk and Feed show.

8. Between 2:00 and 2:30, 88 visitors finished their visit and left the safari park. $\frac{5}{8}$ of those visitors went to the gift shop. How many customers did the gift shop have between 2:00 and 2:30?

$\frac{5}{8}$ of 88 11 x 5 = 55 or 11 + 11 + 11 + 11 + 11 = 55 55 customers went to the gift shop between 2:00–2:30.

9. There are 2 species of flamingos living in the safari park, Caribbean and Chilean. Of the 72 flamingos, $\frac{4}{9}$ of them are Caribbean, which are the brightest pink of all flamingos. How many Caribbean flamingos does the safari park have?

$\frac{4}{9}$ of 72 8 × 4 = 32 or 8 + 8 + 8 + 8 = 32 32 Caribbean flamingos live at the safari park.

10. There are 75 species of fish at the safari park, living in marine and freshwater environments. If $\frac{3}{5}$ of the species live in marine conditions, how many species are freshwater fish?

1 – $\frac{3}{5}$ = $\frac{2}{5}$ so $\frac{2}{5}$ of 75 are freshwater fish. 15 × 2 = 30 or 15 + 15 = 30 30 of the fish species are freshwater fish.

Can you write your own safari park problems for a friend to solve? **Multiple answers possible.**